CS 163 Logic Adder Lab

Fall 2023

October 2, 2023

Make sure to put the name of each team member on this sheet.

1 Overview

1.1 Breadboard Connections

Figure 1 shows the electrical connectivity of a breadboard. Power buses on top and bottom of the board are labeled in blue and red. They are used to carry +5V (V_{cc}) to the devices on your board. The internal circuit nodes (labeled in black) in rows of 5 pins.

1.2 Full Adder Circuit

Figure 2 shows the logic circuit that implements a full adder. We will be building this logic circuit from discrete logic chips in this lab.

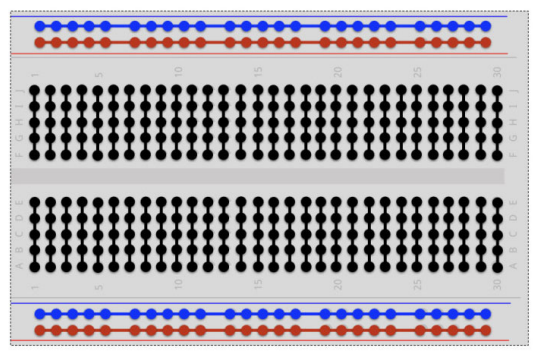

Figure 1: Connectivity of a breadboard.

1.2.1 7400 Series Logic Chips

We will use 7400 series logic chips in this lab to build the full adder.

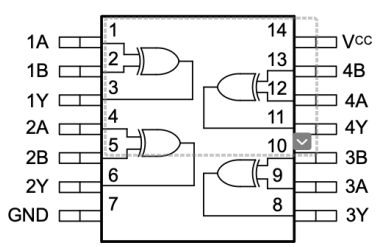

`74HC86` **Quad Exclusive OR** The 74HC86 chip implements four exclusive OR gates on one chip. Figure 3a shows a pinout of the chip. The full chip datasheet is available on the COMP 163 course website.

The 74HC86, 74HC08, and 74HC32 each take a 5V power supply. They use 0V to represent a logic 0 and 5V to represent a logic 1.

(a) Pinout of the 74HC86 quad exclusive OR gate.

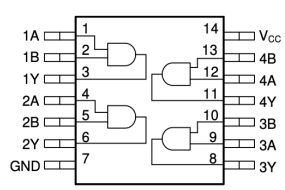

(b) Pinout of the 74HC08 quad AND gate.

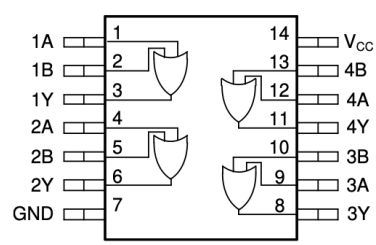

(c) Pinout of the 74HC32 quad OR gate.

Figure 3: Pinouts of the 7400 series logic chips used in this lab.

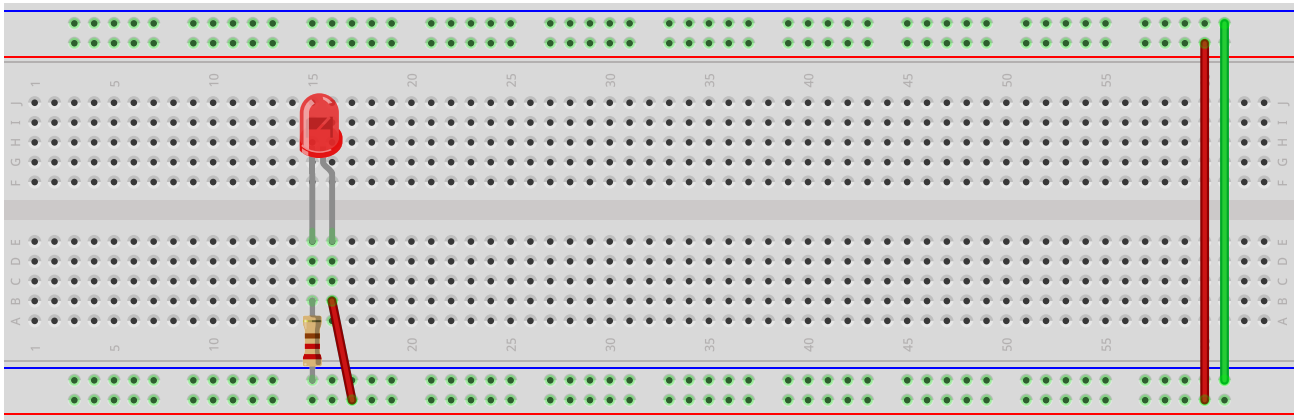

Figure 4: Test your power supply with an LED.

`74HC08` **Quad AND Gate** The 74HC86 chip implements four AND gates on one chip. Figure 3b shows a pinout of the chip. The full chip datasheet is available on the COMP 163 course website.

`74HC32` **Quad OR Gate** The 74HC86 chip implements four OR gates on one chip. Figure 3c shows a pinout of the chip. The full chip datasheet is available on the COMP 163 course website.

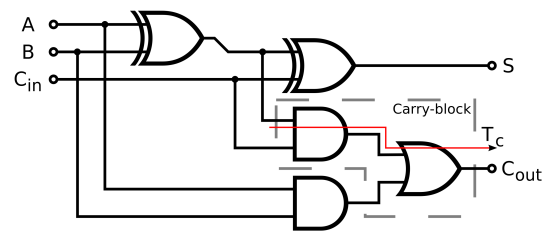

Figure 2: Logic circuit implementing a full adder.

2 Procedure

2.1 Power Supply

You will start by building and testing the power supply on your breadboard. The power supply generates 5V power needed to run the 7400 series logic chips. Your breadboard will draw power from a USB cable that connects to your computer. It distributes 5V and GND to the breadboard's power rails, labeled with blue and green lines on the top and bottom of the breadboard (shown in Figure 1). The output pins of the power supply are labelled VCC and GND (for +5V and GND[1]).

To test your power supply, connect the positive terminal of an LED to +5V. Connect the LED's negative terminal through a 100Ω resister to ground. Figure 4 shows the test configuration. If your power supply is working, the LED should light up.

2.2 Placing Logic Chips

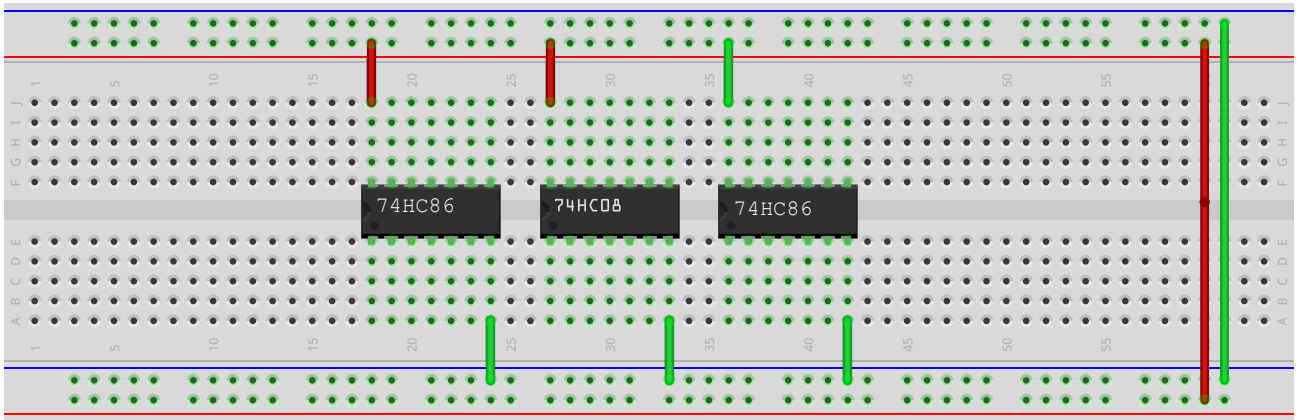

Figure 5: Logic chips placed on the breadboard.

Place your 7400 series logic chips on your breadboard as shown in Figure 5. On each chip, connect the V_{CC} pin to your +5V bus and GND pin to your GND bus.

2.3 Full Adder Sum

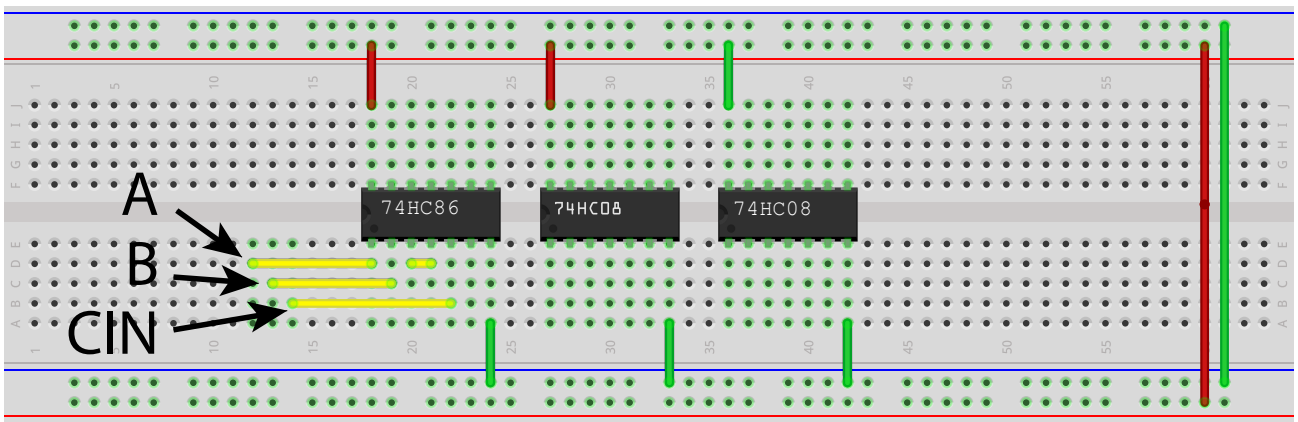

Figure 6: The sum circuit.

Next, build the sum circuit, which generates the S output of the full adder. The sum circuit consists of two XOR gates (Figure 2) that XOR the A, B, and CIN inputs together. Figure 6 shows the circuit connected on the 74HC86

[1]GND is the same as 0V.

XOR chip.

The A and B inputs to the full adder go in to the chip's first XOR gate on pins 1 and 2. The output of the first XOR gate (pin 3) goes in to the input of the second XOR gate on pin 4. Pin 5 (the second input of the second gate) comes from the CIN input signal. The output of the second gate (pin 6) generates the sum output signal.

To test this circuit, connect the S output from pin 6 on the 74HC86 through an LED and a resistor to GND. Use the same LED configuration as the power supply test, but supply power to the LED from the output of the XOR gate instead of from the power supply on the board. Connect the A, B, and CIN signals to +5V power supply or GND. Test different combinations of +5V and GND on the A, B, and CIN inputs to see when the LED lights up. Record the results in Table 1.

Table 1: Sum Output of Full Adder

A	B	CIN	LED
0V	0V	0V	
5V	0V	0V	
5V	5V	0V	
5V	5V	5V	

2.4 Building the Carry Logic

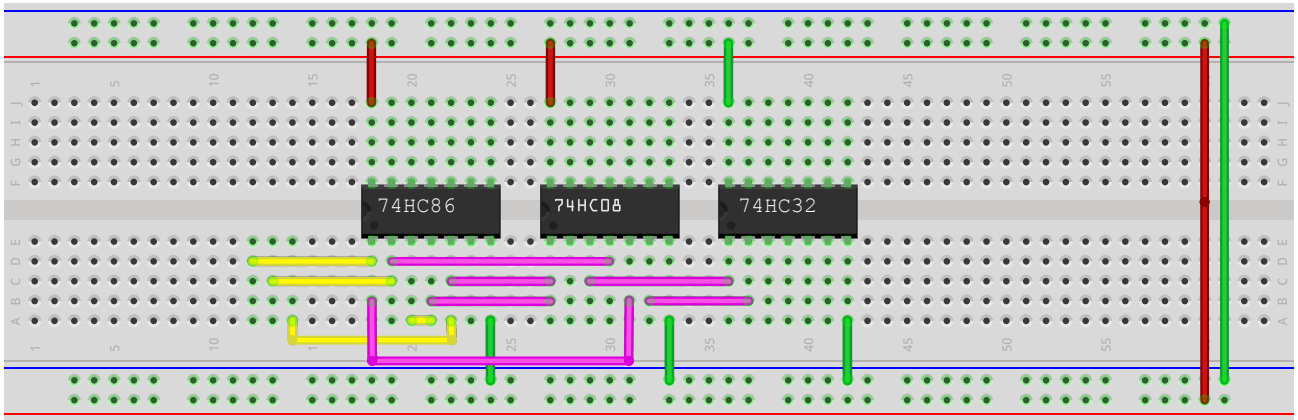

Figure 7: The full adder, including carry logic

Next, build the carry logic for your full adder. Carry logic consists of two AND gates and one OR gate. Figure 7 shows the carry logic in pink wires. The output of the OR gate on pin 3 of the 74HC32 is the full adder's COUT signal.

Test your carry out logic the same way you tested your sum logic. Hook

up the A, B, and CIN inputs to +5V or GND. Connect the S output to an LED and COUT output to a second LED. Record the state of the S and COUT LEDs for different input configurations in Table 2.

Once your group gets the carry logic working, demo to your instructor.

Table 2: Sum & Carry Output of Full Adder

A	B	CIN	COUT LED	S LED
0V	0V	0V		
5V	0V	0V		
5V	5V	0V		
5V	5V	5V		

2.5 2-Bit Adder

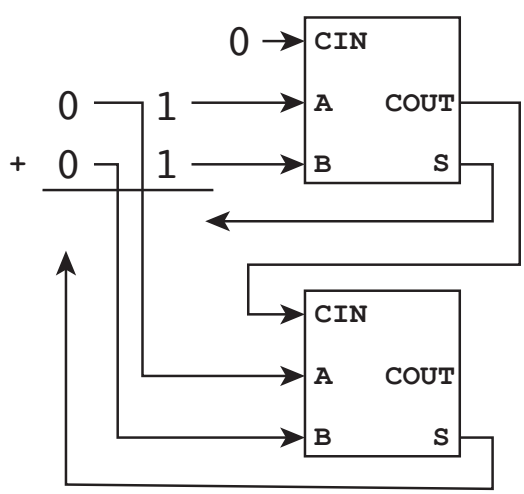

Figure 8: Schematic of a 2-bit adder

The full adder we built can add two 1-bit numbers together. To add 2-bit numbers together, we need to build a second full adder and connect it to the first one we built. A schematic of the 2-bit adder is shown in Figure 8. In the schematic, the two full adders are shown as blocks with their inputs and outputs. Inside each block is the logic from Figure 2.

In this section, you will build a second full adder using the same procedure as you used to build the first. You can use extra gates on your logic chips. As shown in Figure 8, you will connect the carry out from the first full adder to the carry in of the second full adder.

I will not provide breadboard diagrams for the second full adder—you need to figure out the connections on your own. You can use the pinout diagrams in Figure 3.

When you have completed the 2-bit adder circuit, demo to your instructor.